Missing Number Bonds of 10 Jigsaw Worksheet

Write in the missing number to make each jigsaw pair add to 10.

4			5
	7	6	
0			8
1		10	
	3		2

Can you think of two other number bonds of 10?

7	3	6	4	1	9